Identifying Common Factors

I can identify common factors.

1)

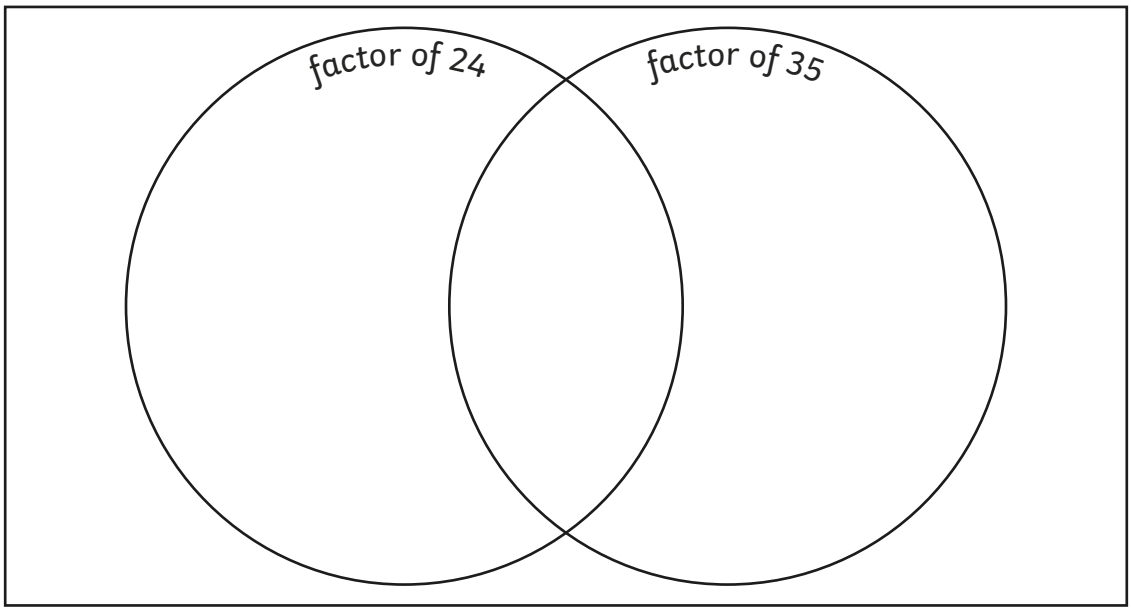

Place the numbers 1-35 correctly onto the Venn diagram.

What are the common factors? _____

2)

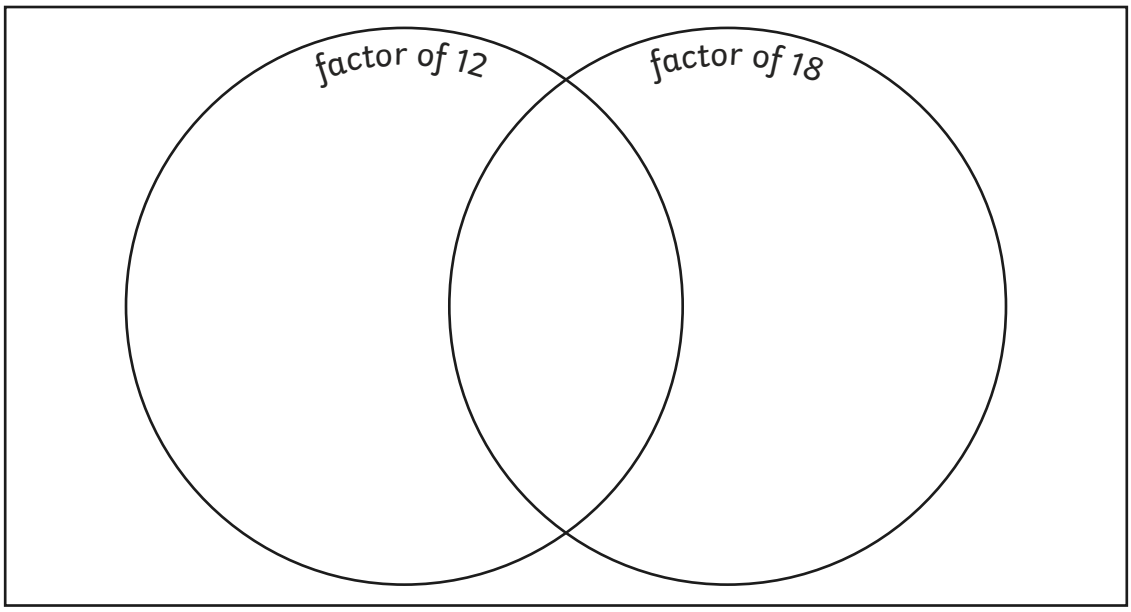

Place the numbers 1-18 correctly onto the Venn diagram.

What are the common factors? _____

What is the highest common factor? _____

3)

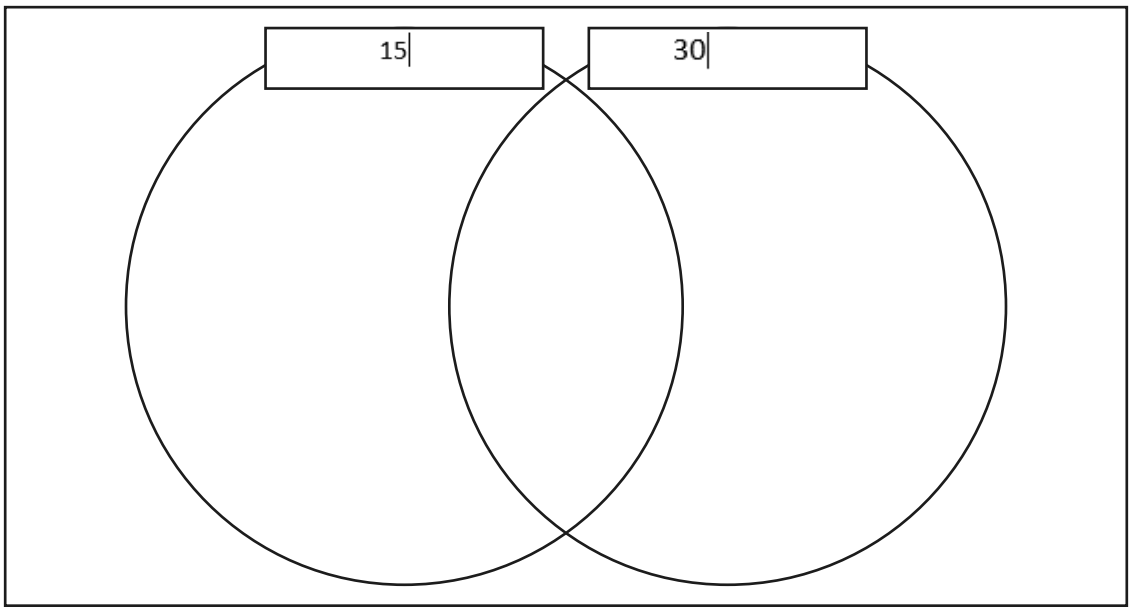

Place the numbers 1 – 30 correctly onto the Venn diagram.

The highest common factor is _____ .

4) Place the numbers 1 – 21 correctly onto the Venn diagram.

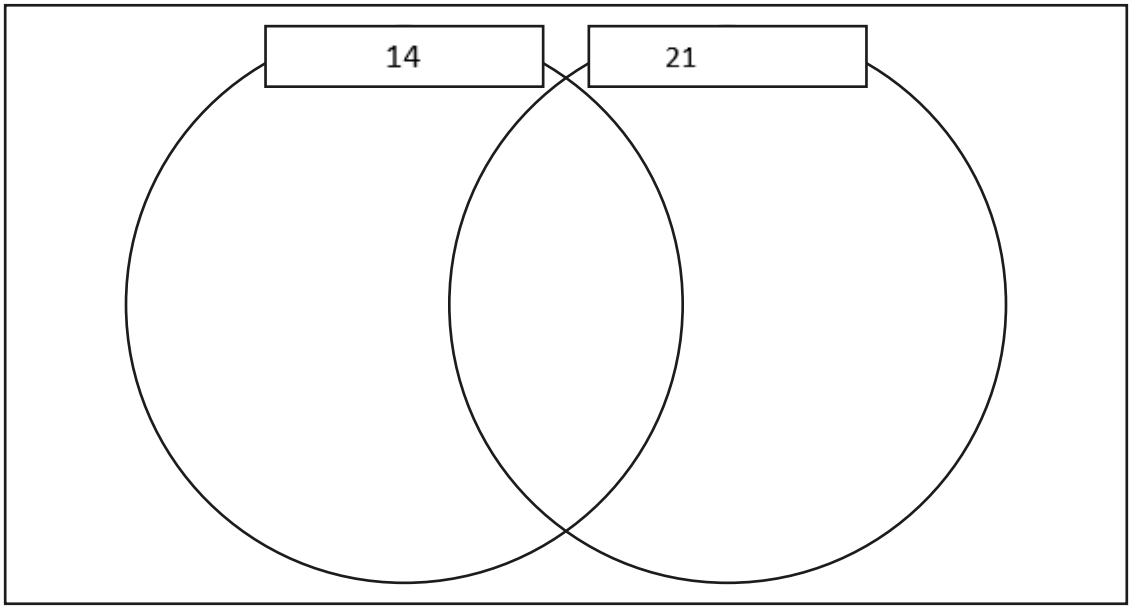

The highest common factor is _____ .

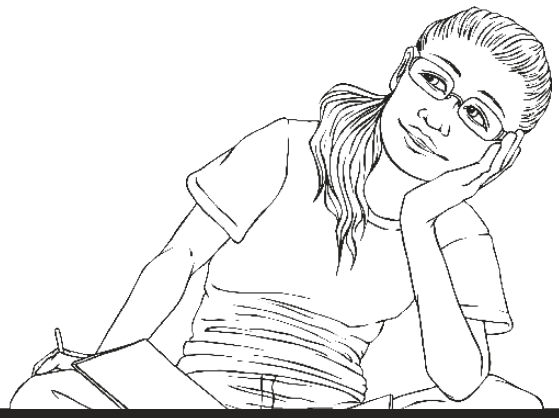

5)

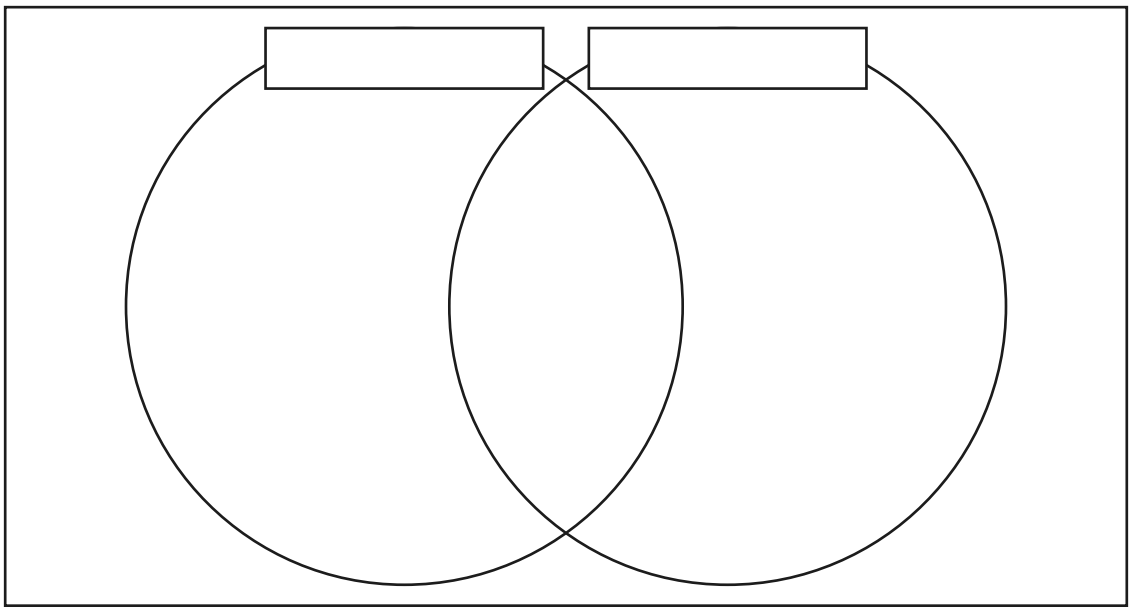

Choose two numbers to compare. Complete the Venn diagram and identify the highest common factor.

The highest common factor is _____ .

6) Choose two numbers to compare. Complete the Venn diagram and identify the highest common factor.

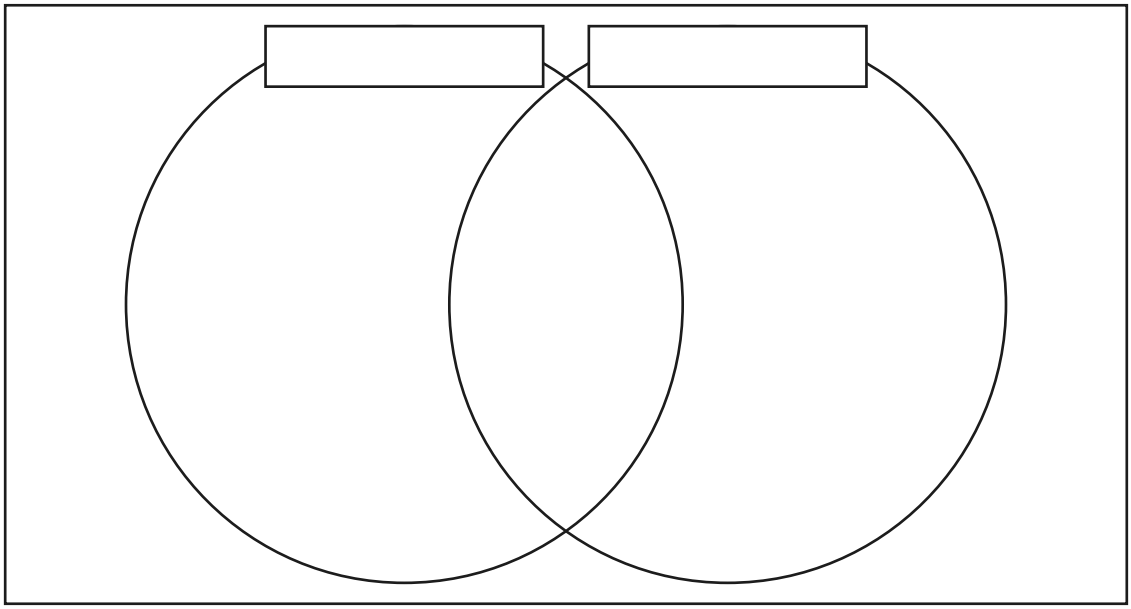

The highest common factor is _____ .

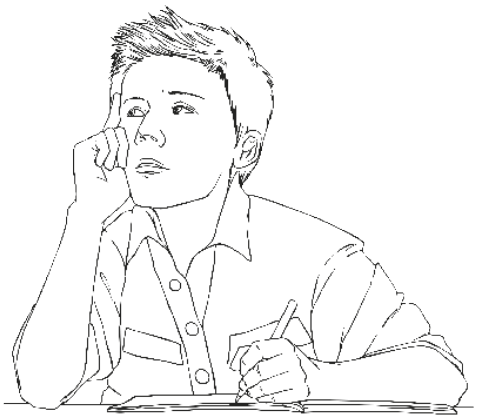

Identifying Common Factors **Answers**

Question	Answer
1.	Place the numbers 1-35 correctly onto the Venn diagram.
	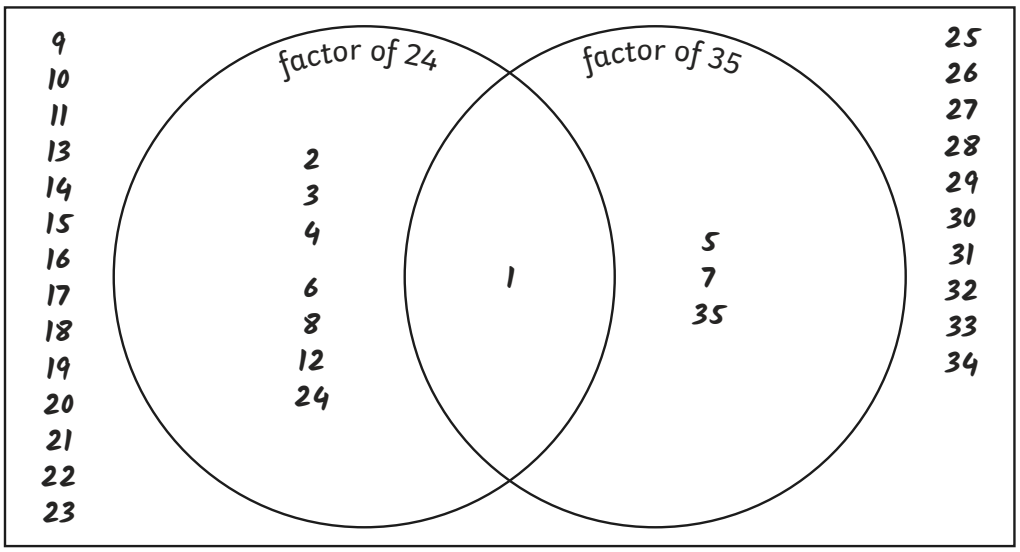 What are the common factors? ***1***
2.	Place the numbers 1-18 correctly onto the Venn diagram.
	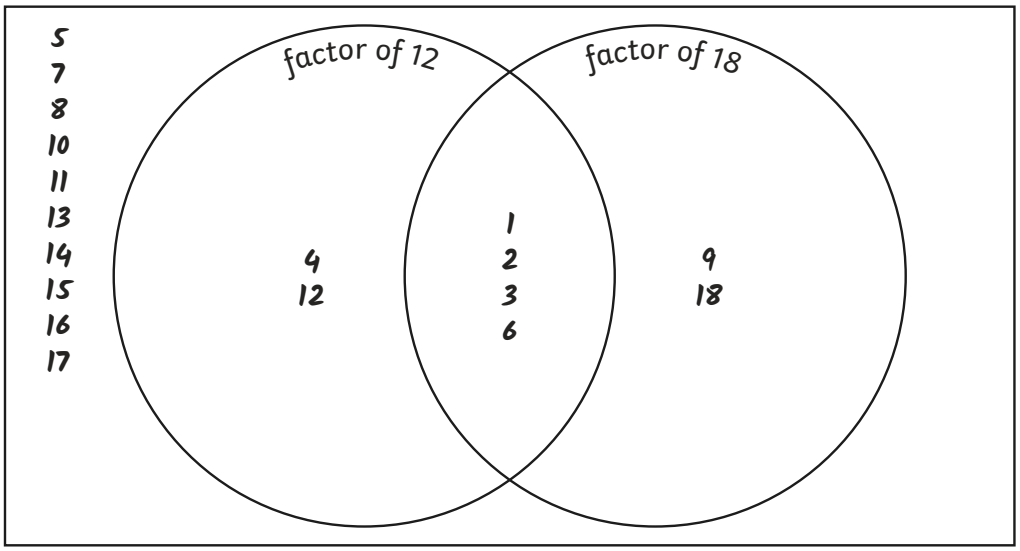 What are the common factors? ***1, 2, 3, 6*** What is the highest common factor? ***6***
3-6.	Choose two numbers to compare. Complete the Venn diagram and identify the highest common factor.
	Multiple answers possible.